Name:

Date:

Counting Pennies (2)

Add each set of coins.

1 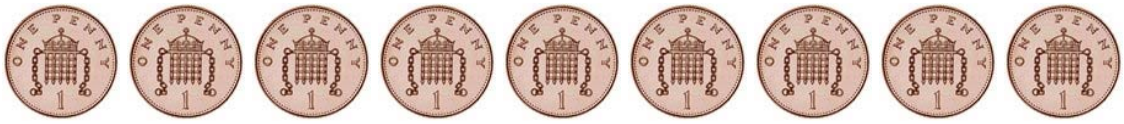 _____

2 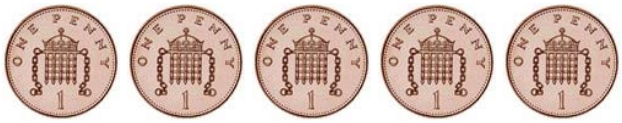 _____

3 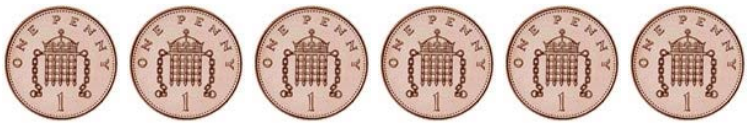 _____

4 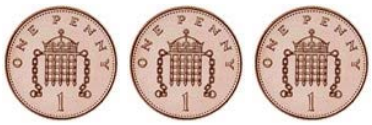 _____

5 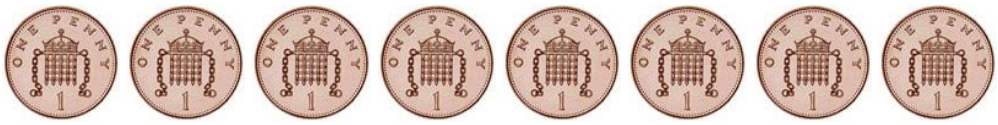 _____

6 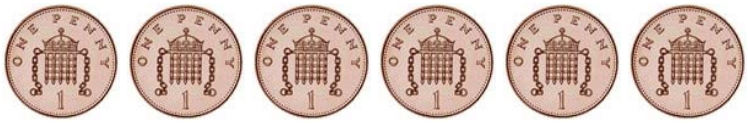 _____

7 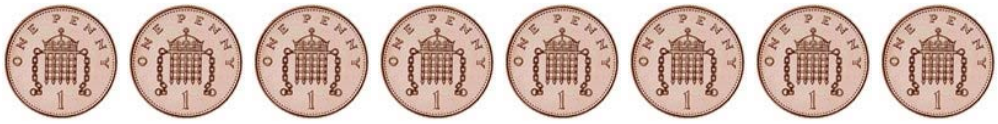 _____

8 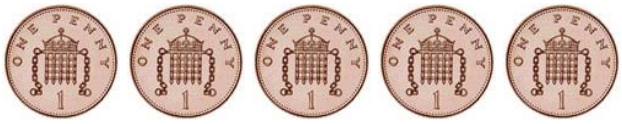 _____

This worksheet may be copied for educational use.